平行と垂直 ①

数楽の家
https://suugakunoie-fukuoka.com/

1 次の図形を まねして 書いてみましょう。

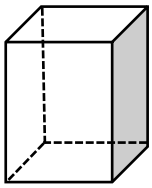

四角柱

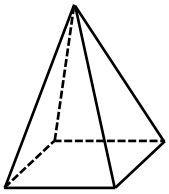

四角錐

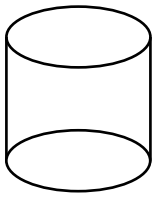

円柱

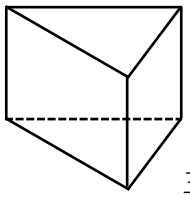

三角柱

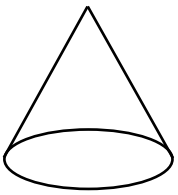

円錐

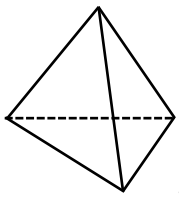

三角錐

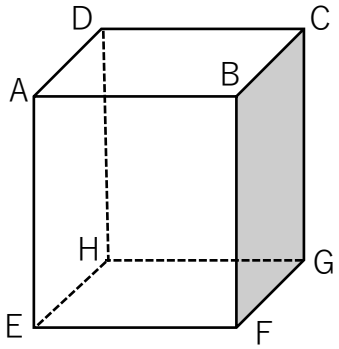

2 次の問題に答えましょう。

① 辺 AB と 平行な辺 を全て答えましょう。

(　　)

② 辺 BF と 平行な辺 を全て答えましょう。

(　　)

③ 辺 AB と 垂直な辺 を全て答えましょう。

(　　)